Name: Datum: Klasse:

Flächen zeichnen

❶ Zeichne die Flächen.

a)

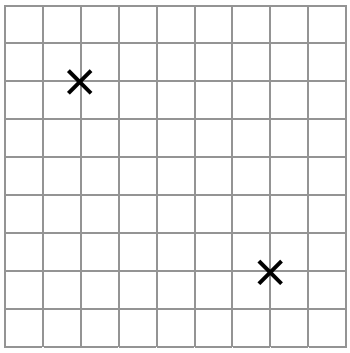

Quadrat

b)

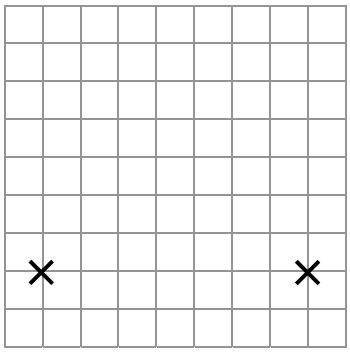

Dreieck

c)

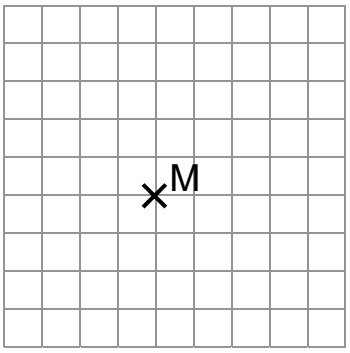

Kreis

❷ Zeichne die Flächen zuerst frei Hand, dann mit Lineal oder Zirkel.

Aufgabe	frei Hand	mit Lineal oder Zirkel
Rechteck 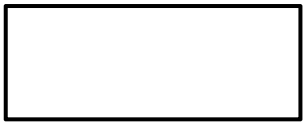		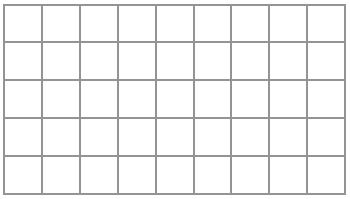
Kreis 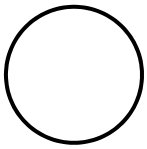		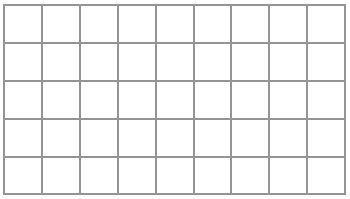

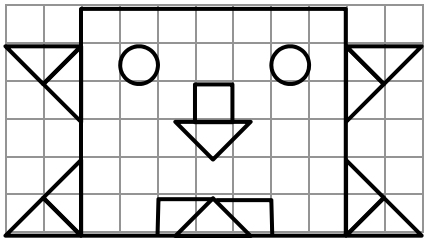

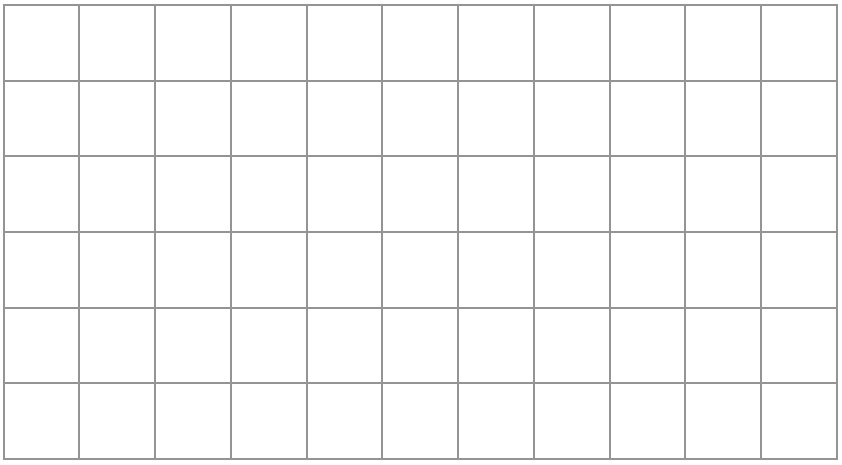

❸ Übertrage in das größere Netz.

© 2018 Cornelsen Verlag GmbH, Berlin
Alle Rechte vorbehalten.

Die Vervielfältigung dieser Seite ist für den eigenen Unterrichtsgebrauch gestattet.
Für inhaltliche Veränderungen durch Dritte übernimmt der Verlag keine Verantwortung.